Ready-to-go Lesson Slides

Year 2

Measurement - Money

Lesson 8
To use different methods to add money

To use different methods to add money

Starter

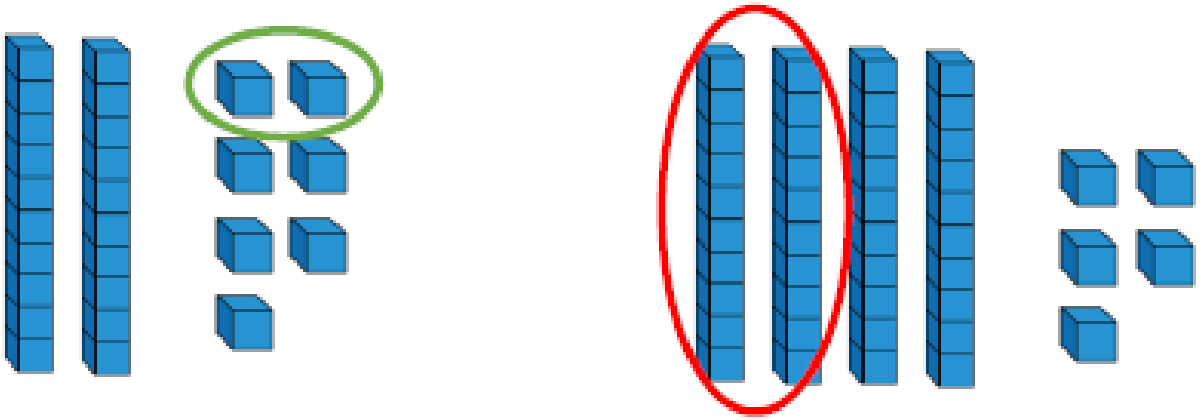

The Base 10 represents money. What coin is represented by each circle?

©White Rose M

To use different methods to add money

Starter

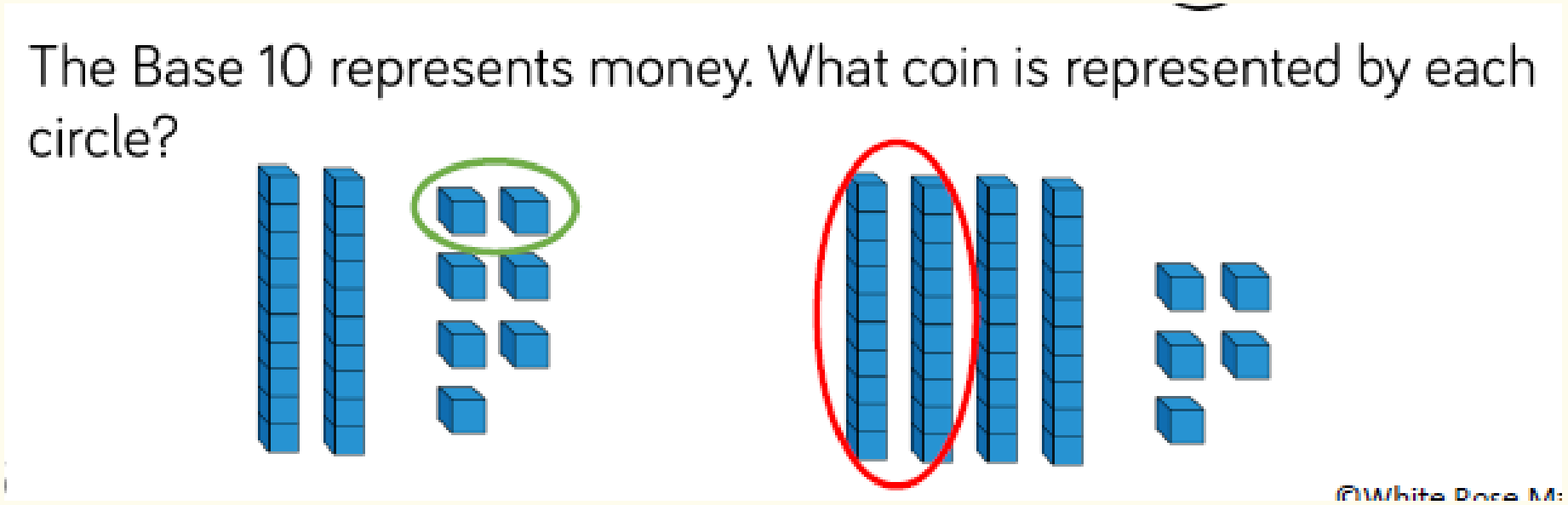

2 ones = 2 1p coins (2p)

2 tens = 2 10p coins (20p)

To use different methods to add money

Guided Practice:

Complete the bar models. You can use number bonds to add these amounts quickly.

17p	10p	4p

£20	£20	£3

£25	£13

Answers

To use different methods to add money

Guided Practice:

Complete the bar models. You can use number bonds to add these amounts quickly.

31p		
17p	10p	4p

£43		
£20	£20	£3

£38	
£25	£13

You can use partitioning to add these totals together or add using Base 10.

£25 + £10 = £35 then add the extra £3
Which gives us the total £38

To use different methods to add money

Guided Practice:

Complete the bar models. You can use number bonds to add these amounts quickly.

31p		
17p	10p	4p

£43		
£20	£20	£3

£38	
£25	£13

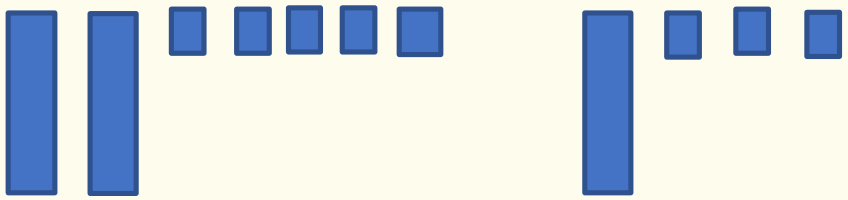

Base 10

25 + 13 = 38

To use different methods to add money

Guided Practice:

Miss Peel goes to the PE shop to buy some equipment

How much do I spend?

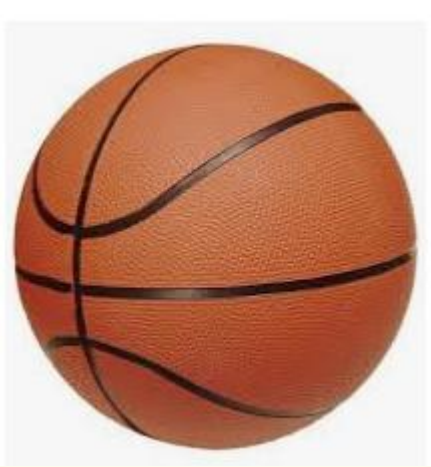

50p

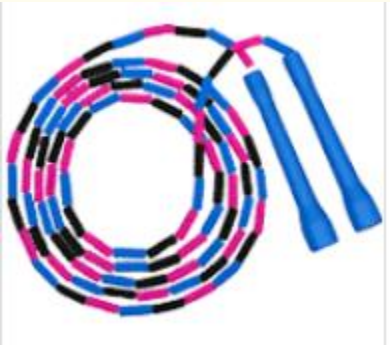

47p

How did you work out your answer?

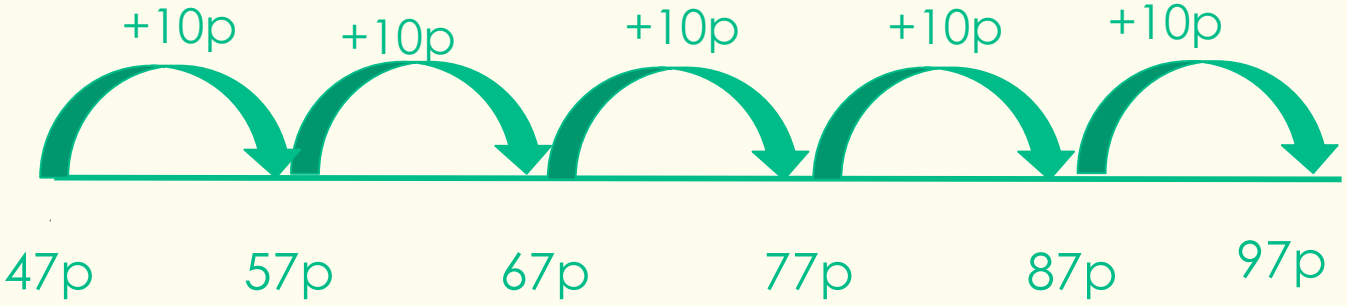

47p + 50p = 97p

We could start at 47p and count on 10p five times. 57,66,77,87,97

Answers

To use different methods to add money

Guided Practice:

How much do I spend?

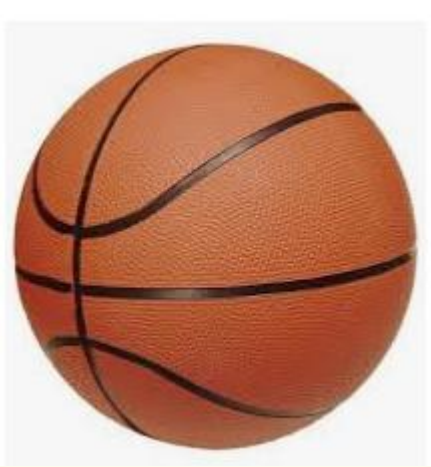

50p

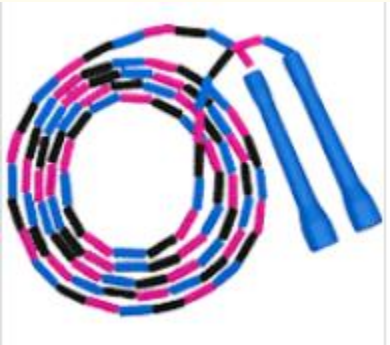

47p

How did you work out your answer?

47p + 50p = 97p

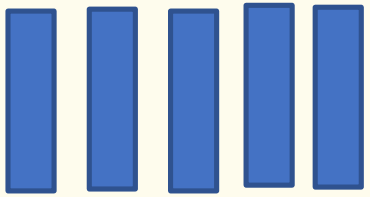

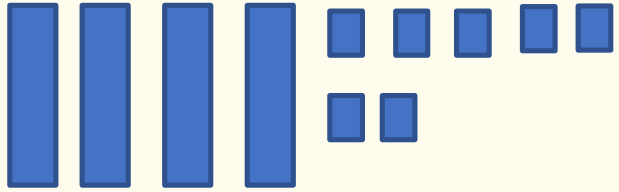

Answers

To use different methods to add money

Independent activity

20p	15p	2p

£10	£10	£8

20p	16p	13p

£13	£13	£7

To use different methods to add money

Activity 2: Spend time choosing two different items to find the total amount. Show me four different examples and include your working out. To extend, choose three items to buy.

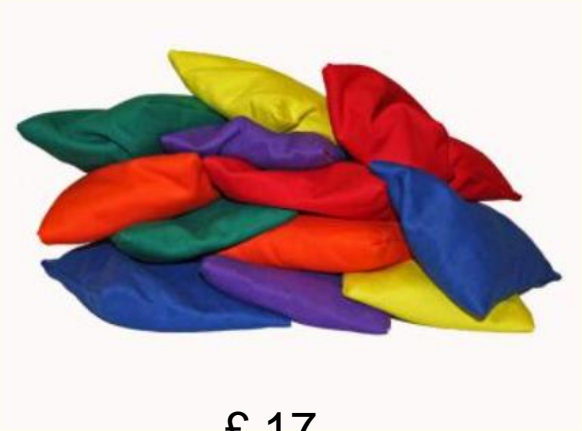

£ 17

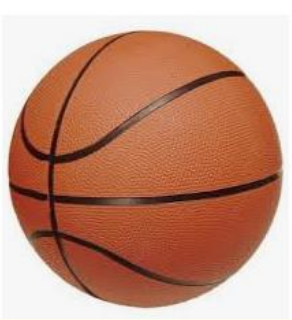

£ 22

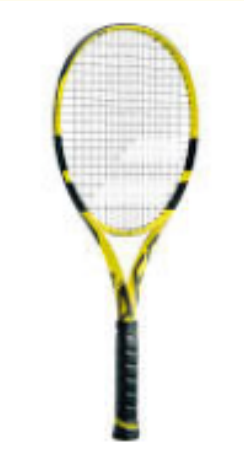

£ 26

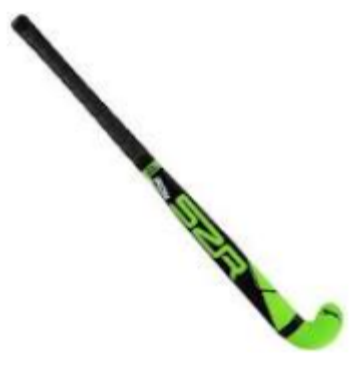

£ 34

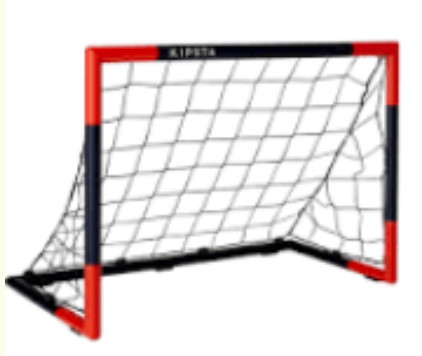

£ 30